LESSON 5.1

NAME _____ DATE _____

Practice A

For use with pages 264–271

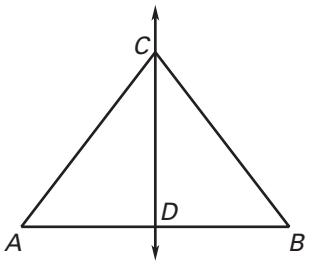

Use the diagram shown. $\overleftrightarrow{CD}$ is the perpendicular bisector of $\overline{AB}$.

1. What is the relationship between AD and AB?
2. What is the relationship between $\angle ADC$ and $\angle BDC$?
3. What is the relationship between AC and CB? Explain.
4. ***True or False?*** Because $\overleftrightarrow{CD}$ is the perpendicular bisector of $\overline{AB}$, $\overline{AC} \cong \overline{AD}$.

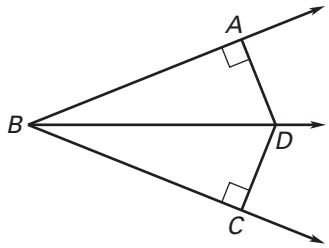

Use the diagram shown. $\overrightarrow{BD}$ is the angle bisector of $\angle ABC$.

5. What is the relationship between $\angle ABD$ and $\angle CBD$?
6. What is the relationship between $\angle DAB$ and $\angle DCB$?
7. What is the relationship between AD and CD? Explain.
8. ***True or False?*** Because $\overrightarrow{BD}$ is the angle bisector of $\angle ABC$, $\overline{AB} \cong \overline{CB}$.

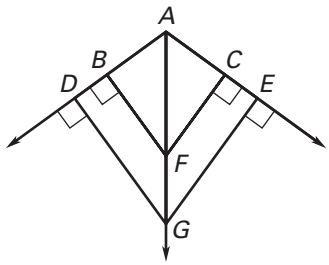

Use the diagram to answer the following.

9. If $m\angle BAF = °54$, then $m\angle CAF =$ ___?___.
10. If $FC = 16$, then $FB =$ ___?___.
11. If $\overline{GD} \cong \overline{GE}$, then what can you conclude about point G?
12. Is $\triangle ABF \cong \triangle ACF$? Explain.

Find the measure of the numbered angles.

13.

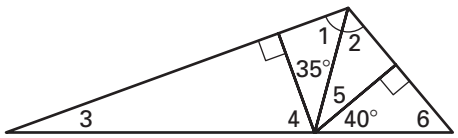

14.

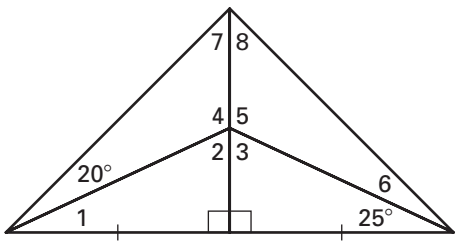

Copyright © McDougal Littell Inc.
All rights reserved.